O'Clock Time

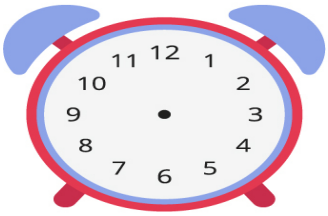

Fill in the missing parts of the clock to match the given times.

1:00

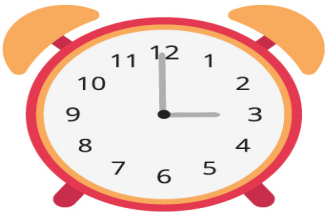

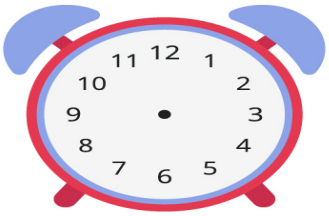

12:00

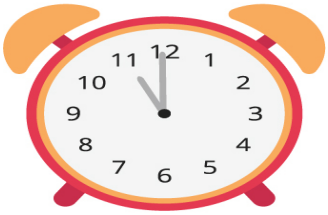

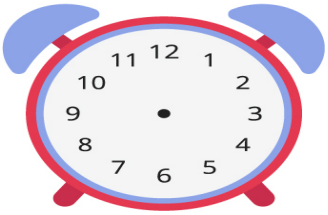

4:00

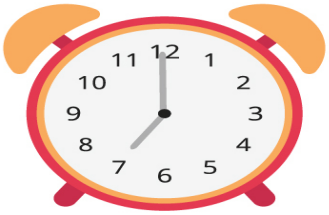

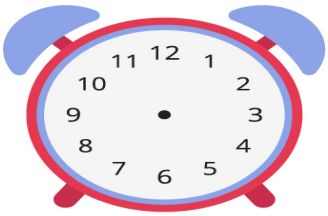

9:00

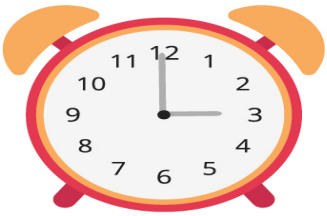

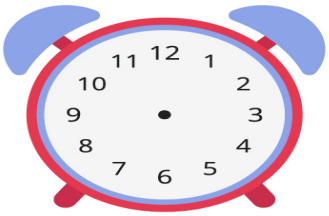

2:00