Name: _____

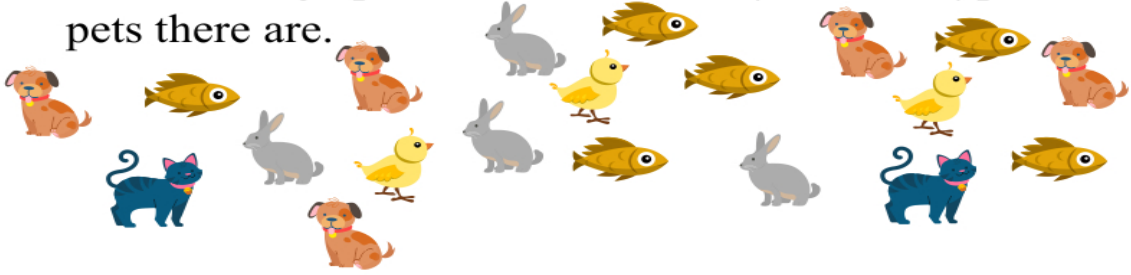

Make a bar graph to show how many of each type of pets there are.

	Number of Pets				
6					
5					
4					
3					
2					
1					
0					
	Dog	Rabbit	Chick	Fish	Cat

1. How many Rabbits are there? ☐

2. How many fewer chicks are there than Fishes? ☐

3. List the pets in order , from fewer to more