Zoo Addition Worksheet 1
Item 3599

Name _____

Zoo Addition

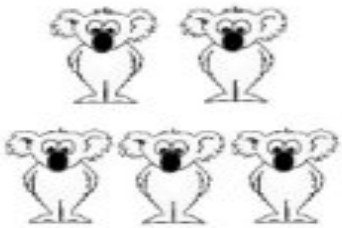

How many 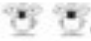 altogether?

2 + 3 = 5

1.

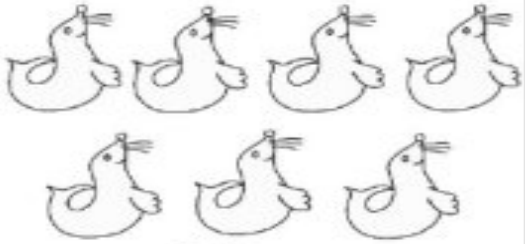

How many 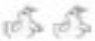 in all?

4 + 3 = _____

2.

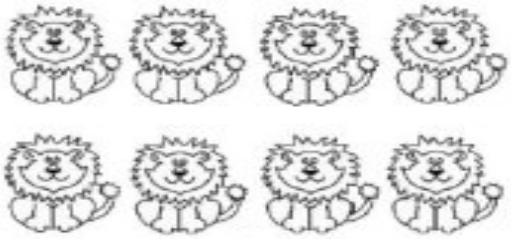

How many 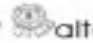 altogether?

4 + 4 = _____

3.

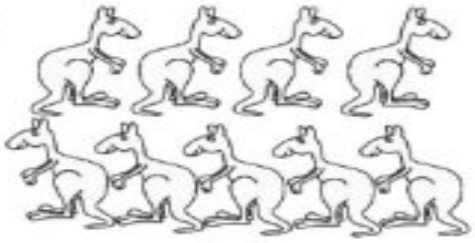

How many 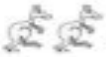 altogether?

4 + 5 = _____

4.

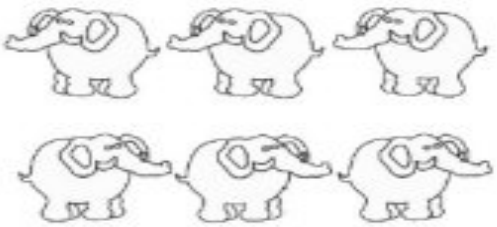

How many 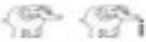 in all?

3 + 3 = _____

Copyright ©2012 T. Smith Publishing. All rights reserved.

www.tlsbooks.com

Graphics ©2012 JupiterImages.