Name _____

A

twenty frames

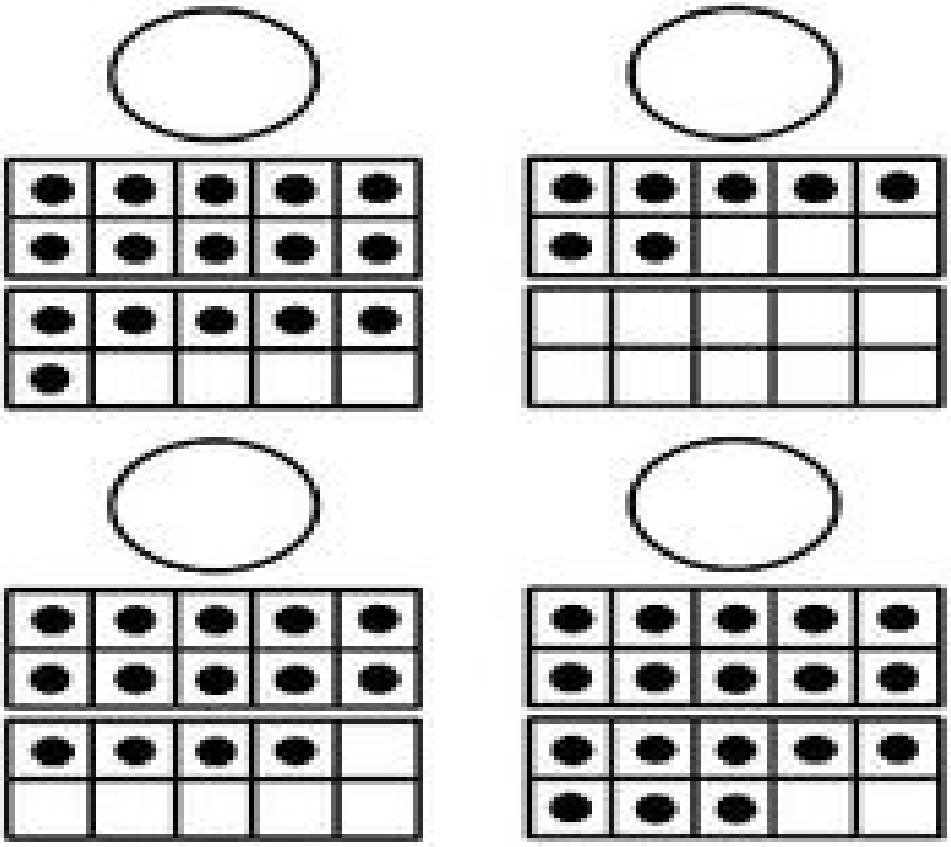

Write the number for each twenty frame.

This was: Easy Just Right Hard
(Circle one)