Name_____

Count the number of objects in each row.

Circle the correct numeral.

1 2 3 4 5	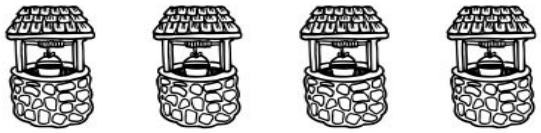
1 2 3 4 5	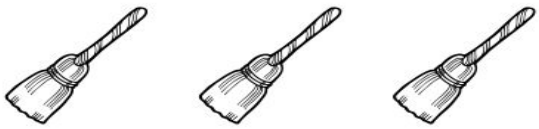
1 2 3 4 5	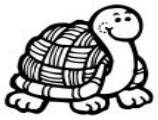
1 2 3 4 5	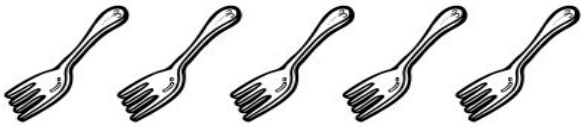
1 2 3 4 5	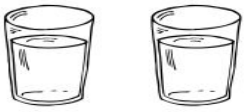