Name _____

Adding Shamrocks!

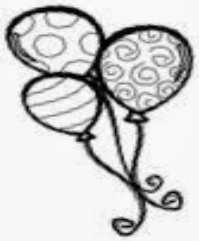

Directions: Add the two groups to find how many in all.

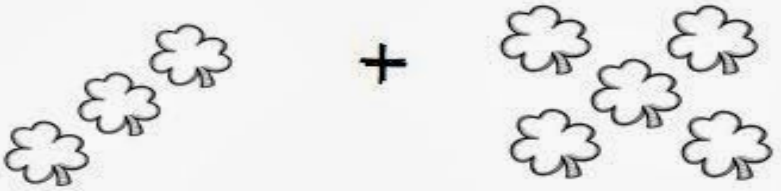

_____ + _____ = ☐

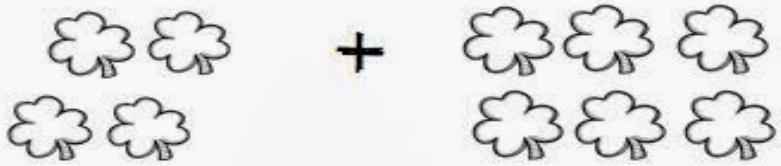

_____ + _____ = ☐

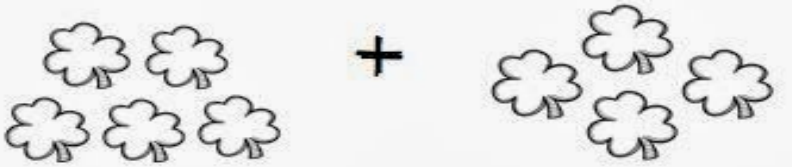

_____ + _____ = ☐

2014 Kindergarten Smarts