Superhero Math

Count the superhero images in each group and write the number on the line below. Write the total number of superhero images on the answer line.

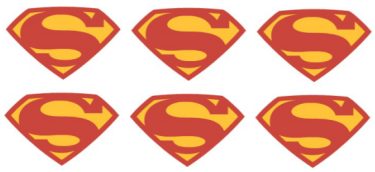

_____ + _____ = _____

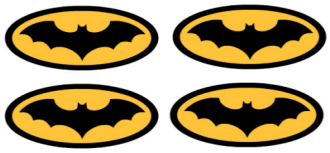

_____ + _____ = _____

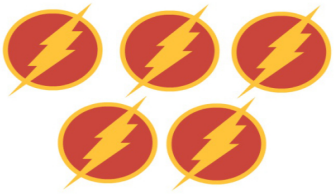

_____ + _____ = _____