Making Change Worksheets

Count the coins and write the change for each purchase.

1)	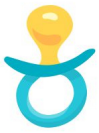 15 ¢	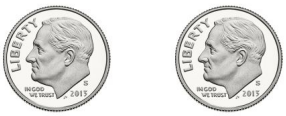	_____ ¢
2)	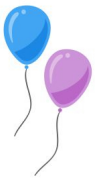 35 ¢	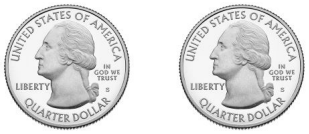	_____ ¢
3)	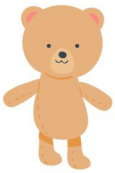 65 ¢	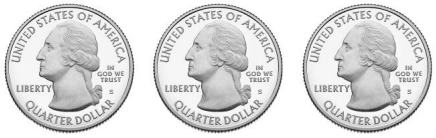	_____ ¢
4)	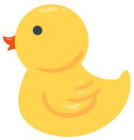 40 ¢	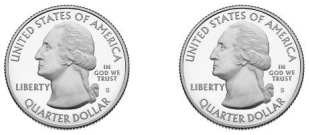	_____ ¢
5)	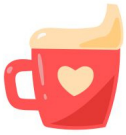 15¢	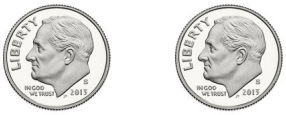	_____ ¢