Frog Counter

Count the frogs in each box and write the number below it.

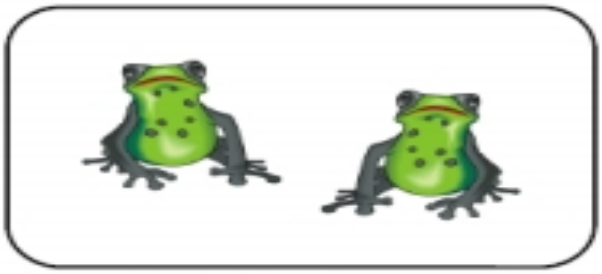

2 2 2

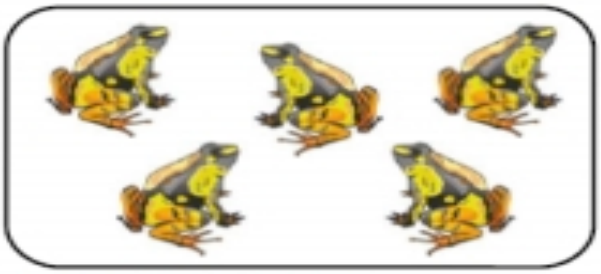

5 5 5

0 0 0

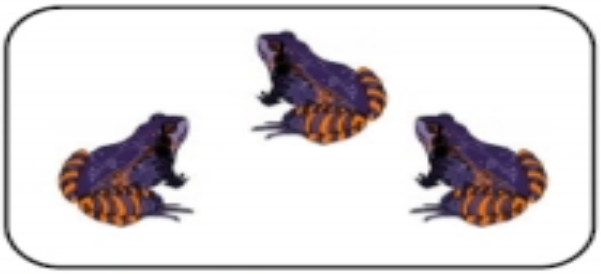

3 3 3

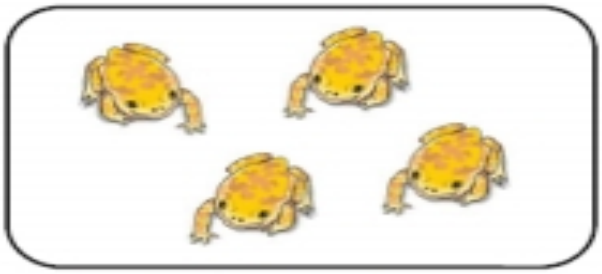

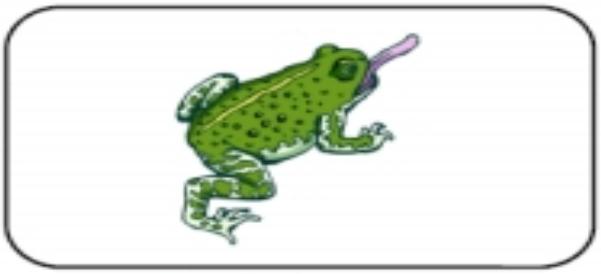