Fraction

Decimals & Precents

Percent	Fraction	Decimal	Picture
62%			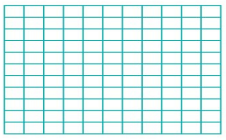
		0.27	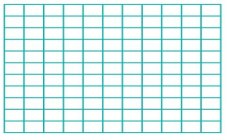
			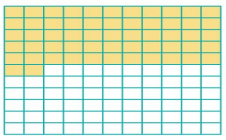
	$\frac{36}{100}$		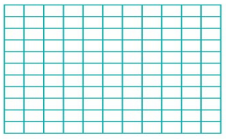
		0.27	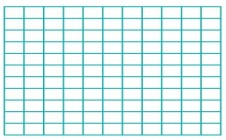

FILL IN THE MISSING PARTS OF THE TABLE, WRITE YOUR ANSWERS IN THE BOXES AND SHADE OF THE BLOCKS IN EACH FIGURE.