HOW MANY PUMPKINS?

Count the pictures and circle the number.

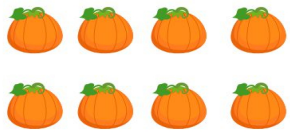 6 7 8	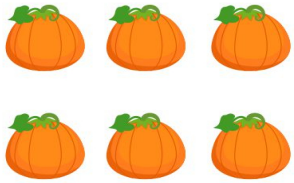 6 7 8	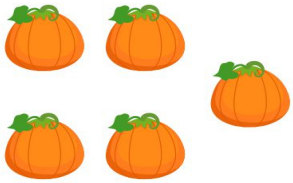 5 6 7
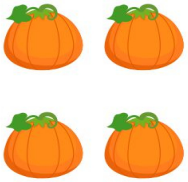 4 5 6	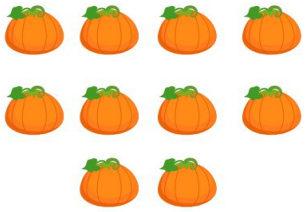 8 9 10	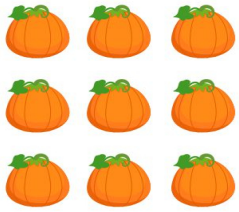 8 9 10
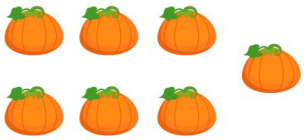 7 8 9	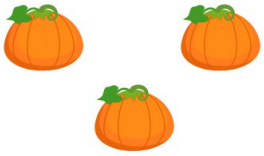 2 3 4	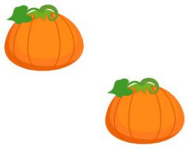 1 2 3